Coimisiún na Scrúduithe Stáit
State Examinations Commission

LEAVING CERTIFICATE EXAMINATION, 2010

WRITE YOUR EXAMINATION NUMBER HERE ☛

MUSIC – HIGHER LEVEL
COMPOSING (100 marks)
THURSDAY 24 JUNE – AFTERNOON 3.15–4.45

STAMPA AN IONAID
(Centre Stamp)

DON SCRÚDAITHEOIR

Móriomlán na marcanna

CEIST	MARC			
1				
2				
3				
4				
5				
6				
IOM				
GRÁD				

INSTRUCTIONS TO CANDIDATES

- *Write your examination number, as required, in the box above.*
- *Answer the questions in the spaces provided in this question-answer book.*
- *You may use the spaces in the middle and at the end of the question-answer book for rough work.*

1. Total of end of page totals	
2. Aggregate total of all disallowed questions	
3. Total mark awarded (1 minus 2)	

ROUGH WORK

Answer TWO questions – ONE from Section A (Melody Composition) and ONE from Section B (Harmony)

SECTION A – MELODY COMPOSITION (40 marks)

Answer ONE QUESTION ONLY *in this section*: Q1 *or* Q2 *or* Q3

Q.1

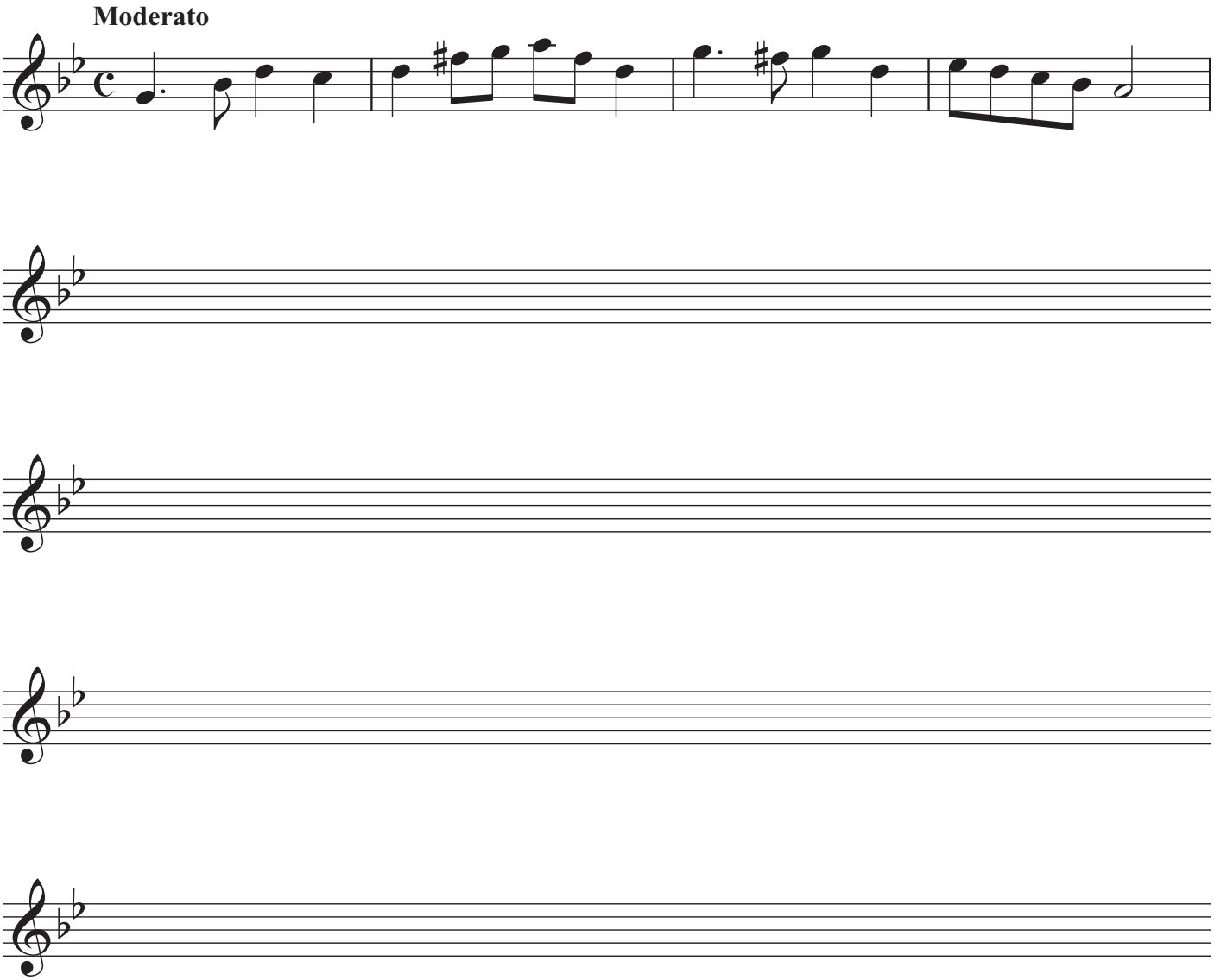

CONTINUATION OF A GIVEN OPENING

• Continue the opening below to make a 16–bar melody.

• Add appropriate performing directions (phrasing and dynamics) to the melody.

• Choose a suitable instrument for your melody from the following list:

❒ flute ❒ clarinet ❒ violin ❒ descant recorder

(40)

Q.2

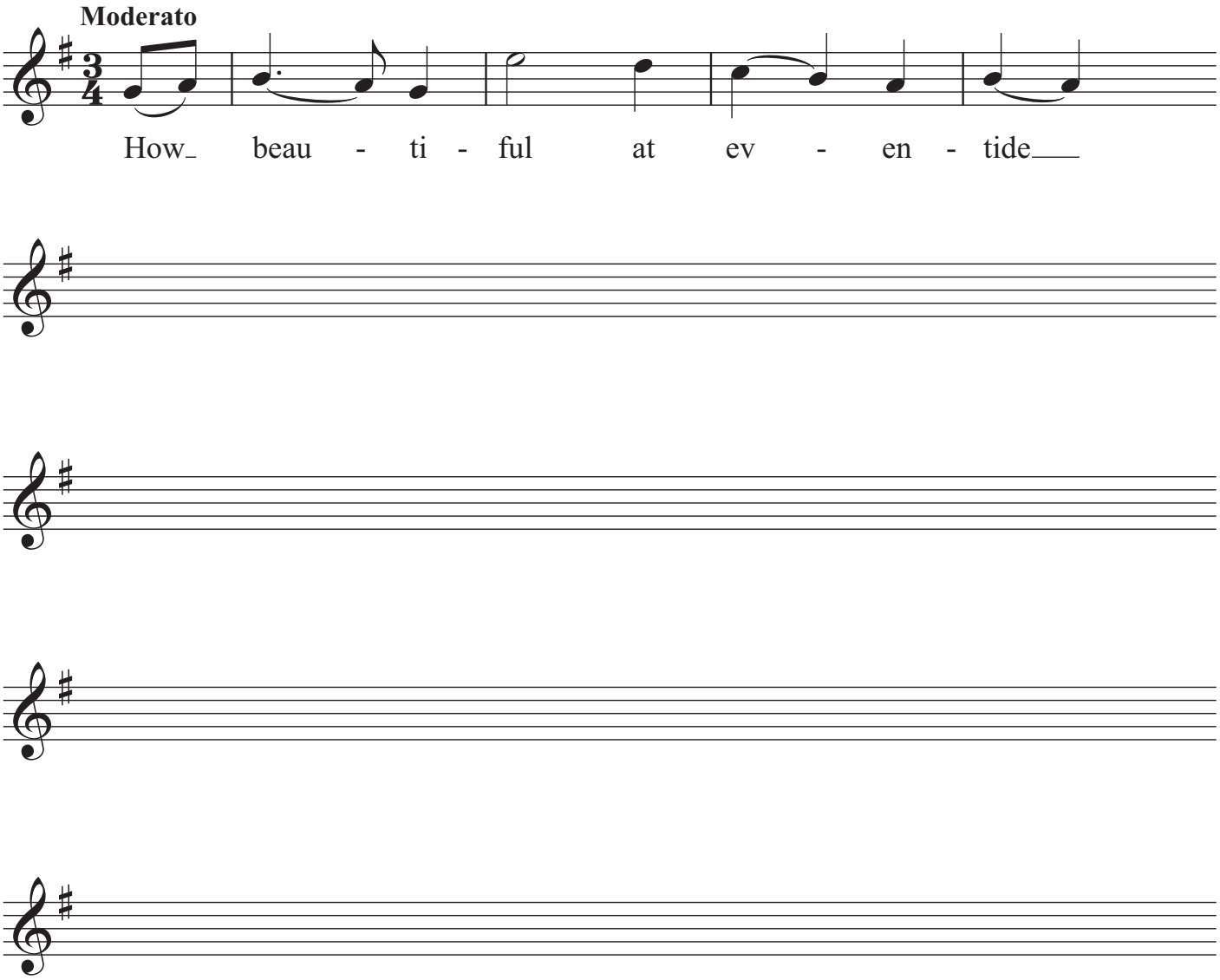

SETTING MUSIC TO A GIVEN TEXT

Here is an extract from *Lucy's Song* by Charles Dickens.

How beautiful at eventide
To see the twilight shadows pale,
Steal o'er the landscape, far and wide,
O'er stream and meadow, mound and dale.

- The opening line has been set to music below.
- Set the remaining words to make a melody of 16 bars. (You may exceed this number of bars, and include a modulation, if you wish.)
- Add appropriate performing directions (phrasing and dynamics) to the melody.

(40)

Q.3

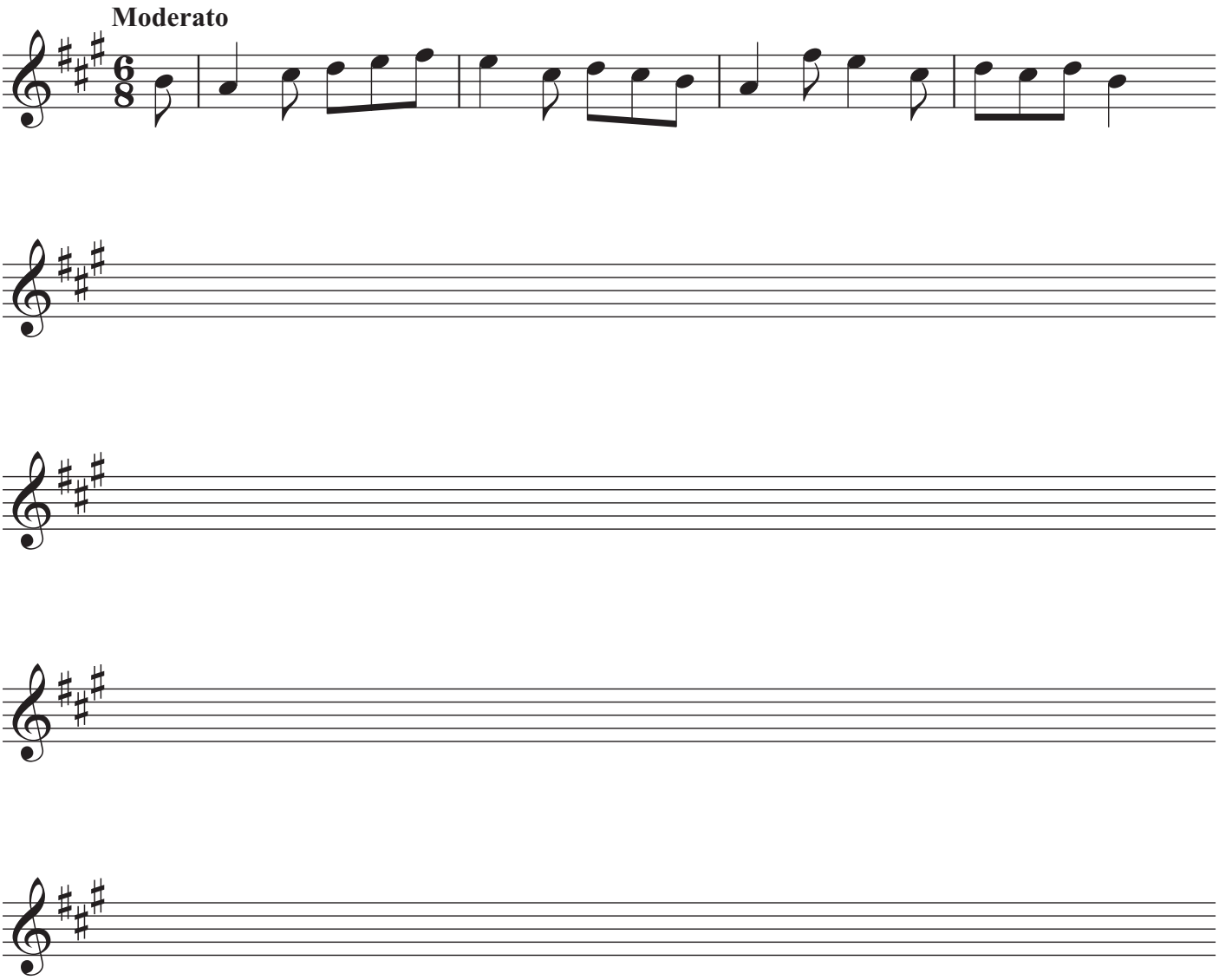

COMPOSING TO A GIVEN DANCE RHYTHM OR METRE OR FORM

The opening phrase of a gigue is given below.

• Continue the given opening to make a 16-bar melody.

• Use the form AA^1BB^1.

• Include a modulation to the dominant at a suitable point.

• Add appropriate performing directions (phrasing and dynamics) to the melody.

• Choose a suitable instrument for your melody from the following list:

❒ violin ❒ horn ❒ flute ❒ trumpet

(40)

SECTION B – HARMONY (60 marks)

Answer ONE QUESTION ONLY *in this section*: Q4 *or* Q5 *or* Q6

Q.4 COMPOSING MELODY AND BASS NOTES FROM A SET OF CHORDS

PREPARATORY WORK

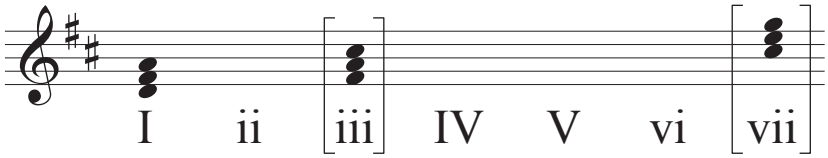

• Plot the chords available in the key of D major, either in the chord bank grid *or* on the stave below.

Notes of chord	A F♯ D		C♯ A F♯				G E C♯
Chord symbol	D		F♯m				C♯dim
Roman numeral	I	ii	iii	IV	V	vi	vii

ROUGH WORK

B	
BQ	
MEL	

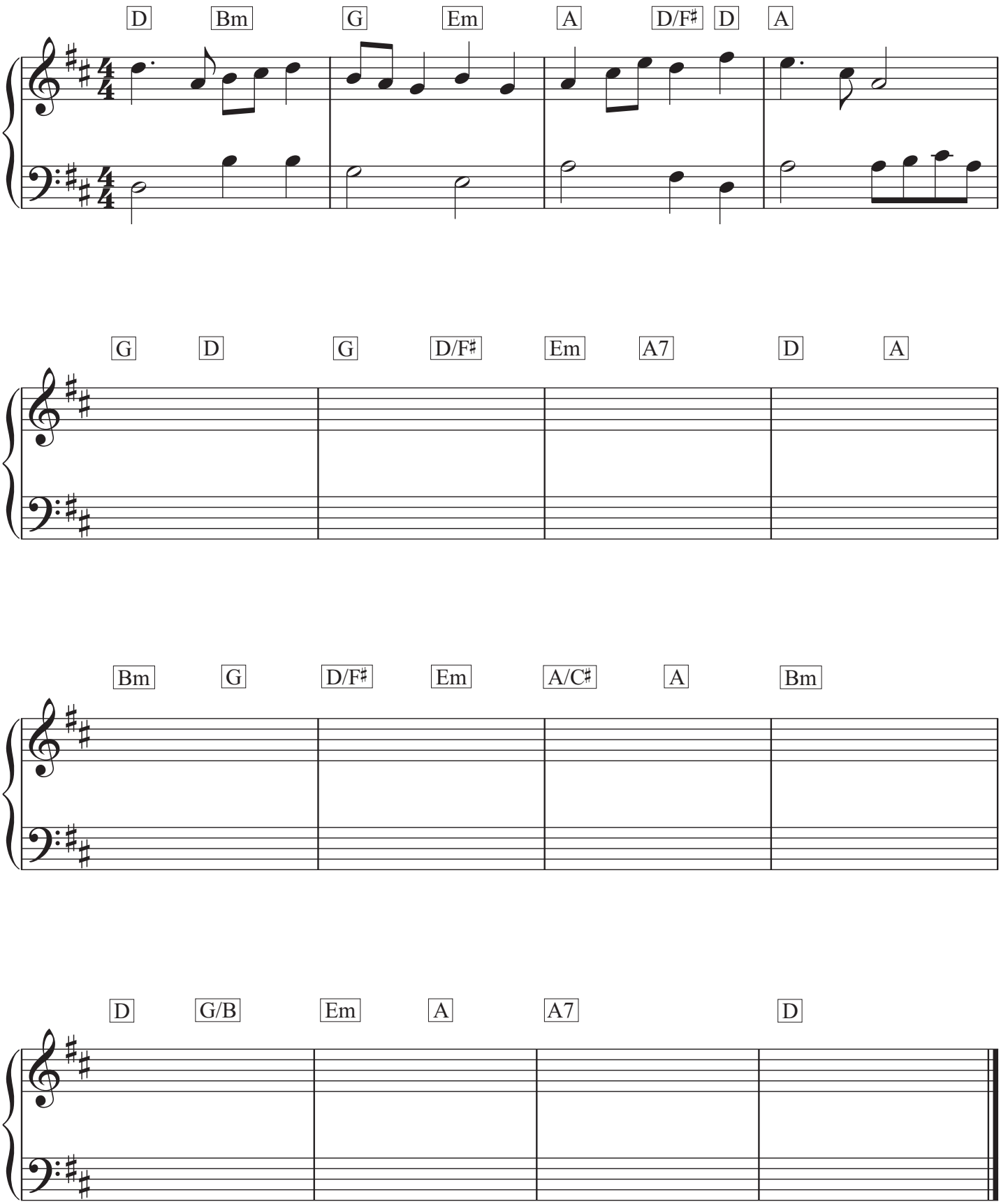

• Study the piece of music below.

• Using the chords indicated, compose melody and bass notes to complete the piece in the given style.

(60)

Q.5 COMPOSING BASS NOTES AND CHORD INDICATIONS TO A GIVEN TUNE

PREPARATORY WORK

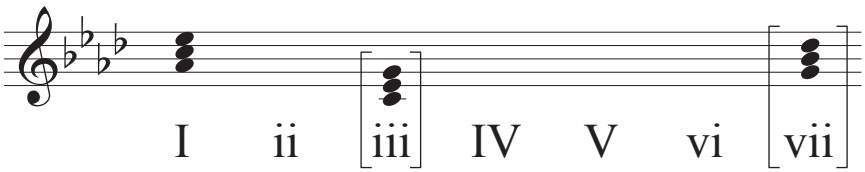

• Plot the chords available in the key of A♭ major, either in the chord bank grid *or* on the stave below.

Notes of chord	E♭ C A♭		G E♭ C				D♭ B♭ G
Chord symbol	A♭		Cm				Gdim
Roman numeral	I	ii	iii	IV	V	vi	vii

ROUGH WORK

C	
CH Q	
B	
BQ	

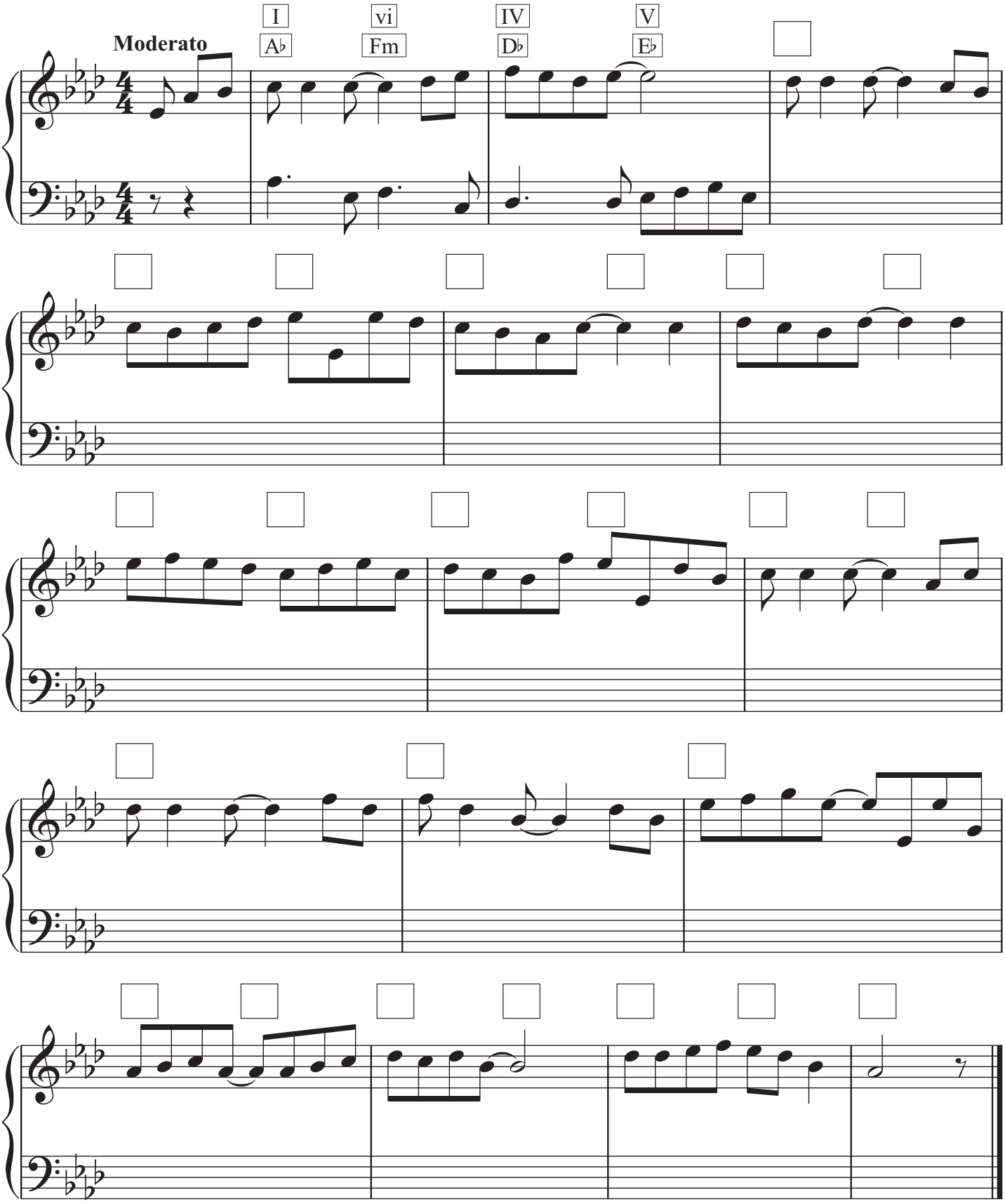

• Study the piece of music below.

• Insert suitable bass notes and chord indications in the style of the given opening.

• Do *not* repeat the same chord *in the same position* in adjacent boxes.

• You may use chord symbols or Roman numerals, but not both.

(60)

Q.6 ADDING A COUNTERMELODY OR DESCANT AND CHORDAL SUPPORT TO A GIVEN TUNE

PREPARATORY WORK

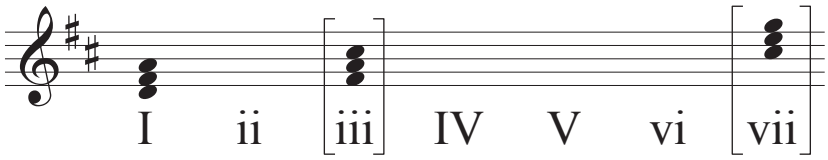

• Plot the chords available in the key of D major, either in the chord bank grid *or* on the stave below.

Notes of chord	A F♯ D		C♯ A F♯				G E C♯
Chord symbol	D		F♯m				C♯dim
Roman numeral	I	ii	iii	IV	V	vi	vii

ROUGH WORK

CH	
CAD	
DESC	

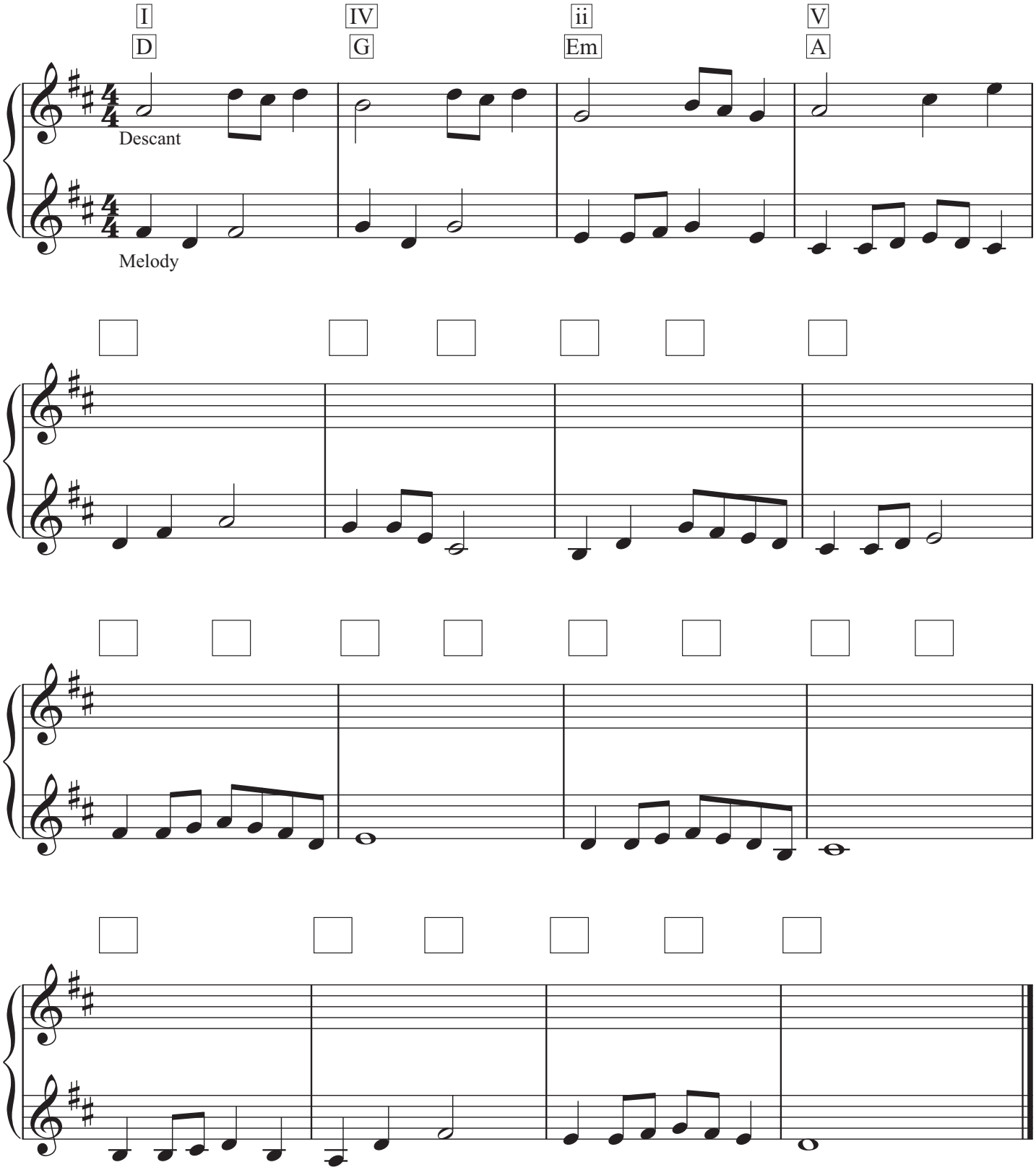

• Study the piece of music below.

• Insert suitable chord indications in the boxes provided and continue the descant part in the given style to complete the piece.

• You may use either chord symbols or Roman numerals, but not both.

• Do not repeat the same chord *in the same position* in adjacent boxes.

(60)

ROUGH WORK

ROUGH WORK

ROUGH WORK

ROUGH WORK

BLANK PAGE